Rama Devi International School

SESSION: 2025-26

Summer Holiday Homework

CLASS - 3

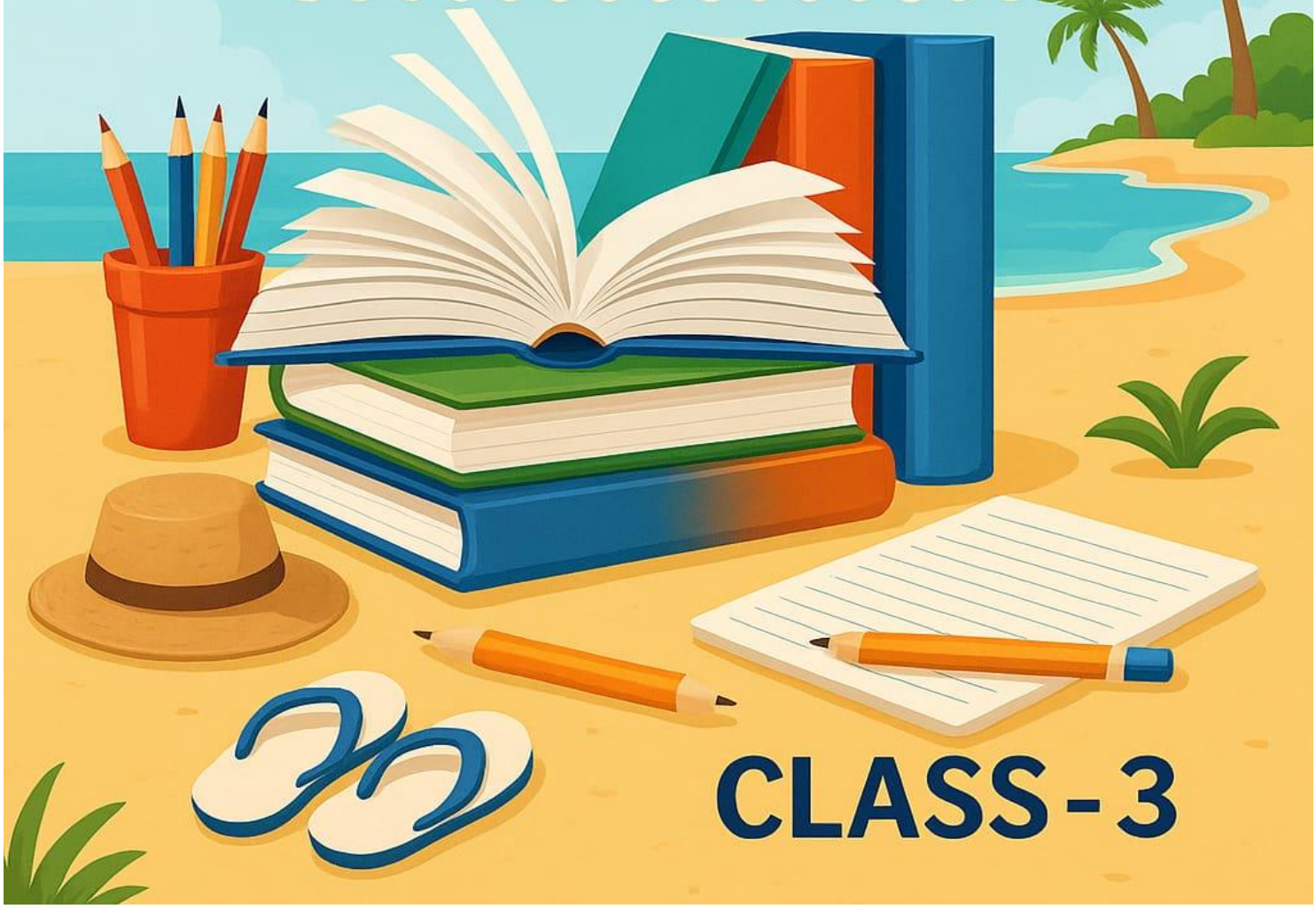

CLASS - 3

Dear students 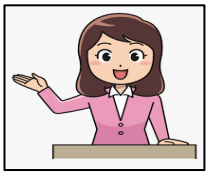

Learning is the beginning of wealth. Learning is the beginning of health.
Learning is the beginning of spirituality.
Searching and learning is where the miracle process all begins.

—Jim Rohn

The summer vacation, this time would not be ice creams, candies and cool pools,but time can be utilised in honing skills and interests. It is easy to bloom, then to bud, but you are responsible young members of the nation and it's our duty to follow rules. Here are some holiday activities designed for creative utilisation of time.
Give a flight to your imagination and spend time purposely. This summer vacation the holiday homework so designed by the mentors of the school is a medium for you all to achieve the motto of "Fun and Learn".

REMEMBER 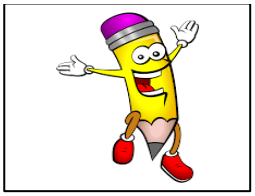

- Neatness and hygiene are part of your routine.
- Holidays homework is a part of subject enrichment and will be assessed on the basis of creativity and efforts of the students.
- It's a perfect time to enhance your speaking skills and vocabulary by conversing in English with your family and siblings.
- Reading is essential for those who seek to rise above the ordinary. Spend your quality time reading purposeful books.
- Schedule your time for activities so that there is no piling up for the last moment.
- Holiday homework should be your authentic creative work.

HOLIDAYS HOMEWORK (FOR ALL SUBJECTS) MUST BE SUBMITTED AS PER THE MENTIONED DATES.

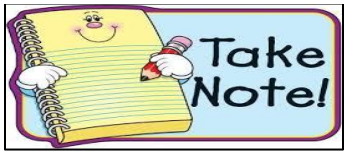

DATE	SUBJECTS
02/07/2025	ENGLISH
03/07/2025	HINDI
04/07/2025	MATHS
07/07/2025	E.V. S
08/07/2025	COMPUTER + G. K

NOTE: *The marks of holiday homework will be included in your exam. Kindly submit the holiday homework on the above-mentioned schedule, later it will not be accepted by the class teacher.*

- *Vacations are the best time to relax and enjoy. Summer vacation is the reason behind fun in the sun, beach and shadow of the umbrella.*
- *This is to inform all the students that the summer vacation is going to begin on 20th May, 2025 and will end on 30th June, 2025.The school will reopen on 1st July,2025*

We hope you have a fantastic vacation with your family.
Have a wonderful summer vacation!

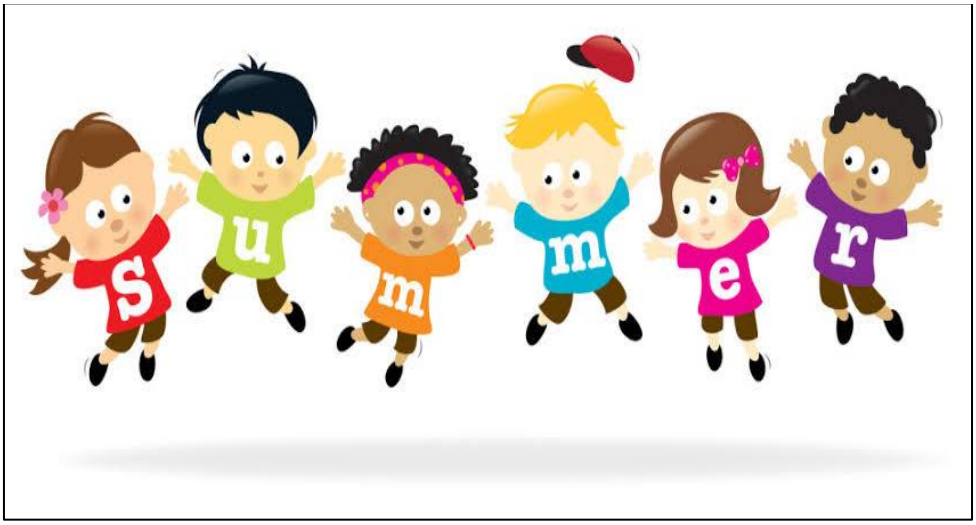

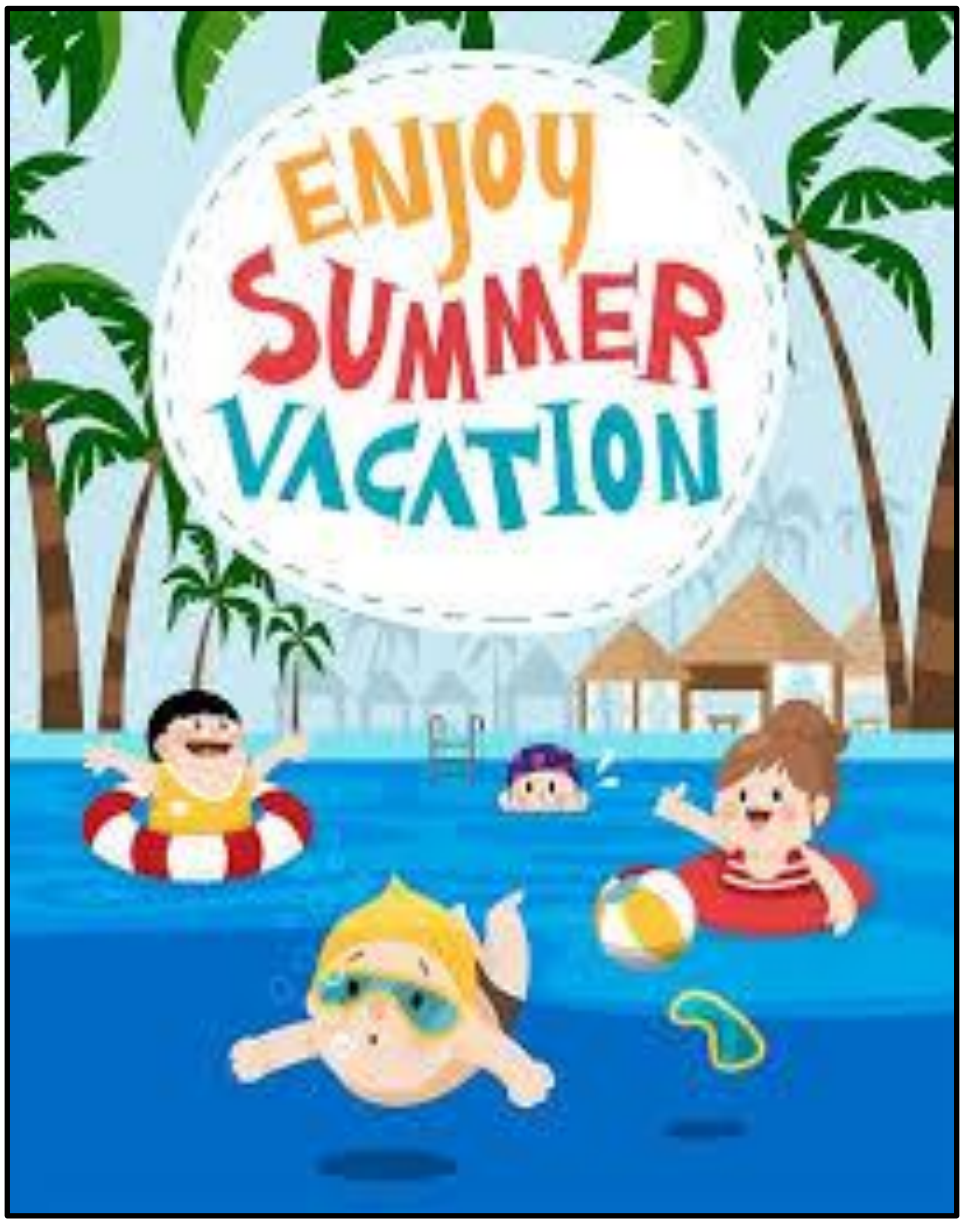

ENGLISH

Q1. Let's words.

Some nouns go together with other nouns to form new words. For example,

- Neem tree
- water tank
- shed door

Here, the highlighted words are nouns that have been used as adjectives.

Write the nouns which go together with the following words. application based

	bottle		cake		salad
	race		shoes		tennis

Q2.

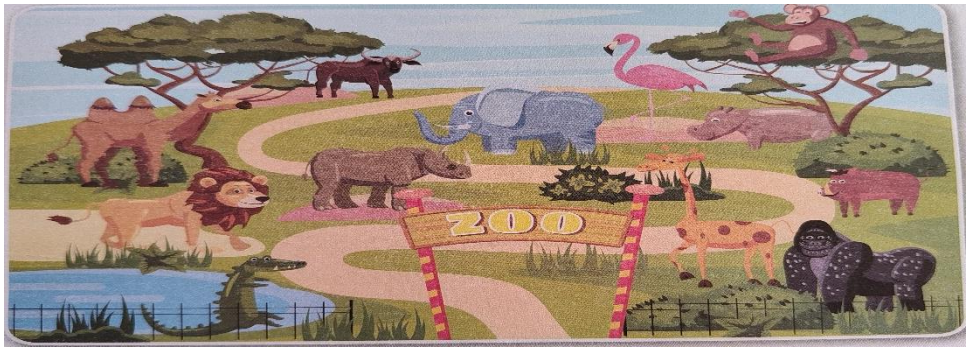

Look at the picture carefully. Do you think the animals are happy? Would they like to stay in zoo cage forever? Share your feelings with us.
(**emotional intelligence, observation skill)**

Q3. THE NCF CONNECT (art integration) Draw the picture of an animal and write few sentences about its food and habitat.

Q4. Do a page of writing daily, to improve your handwriting.

हिन्दी

ग्रीष्मावकाश गृहकार्य कक्षा-3

(नोट:- सम्पूर्ण ग्रीष्मावकाश का कार्य निर्देशानुसार व्याकरण उत्तर पुस्तिका एंव चार्ट पेपर मे लिखना है।)

(1) मेरा प्रिय मित्र पर अनुच्छेद लिखिए।

(2) किन्हीं विभिन्न पेड़ो की एक- एक पत्ती चार्ट पेपर पर चिपकाकर उनकी विशेषताएं लिखिए

(3) चार्ट पेपर पर रेल के डिब्बो का चित्र बनाकर उसमे अपनी कक्षा के मित्रो का नाम लिखिए।

(4) भारत के राष्ट्रीय प्रतीक के बारे में लिखिए। और चित्र चिपकाए

(5) पंचतंत्र की कहानियों को पढ़िए।

MATHEMATICS

Instruction: ***Following work to be done in given worksheet, take printout and paste it in mathematics notebook.***

Q1. Multiple Choice Questions.

(a) Which of the following is equal to 225?

(a) 100 more than 125 (b) 25 more than 200

(c) 75 less than 300 (d) all of these

(b) A number is 2000 more than 896. What is the number?

(a) 8296 (b) 8962

(c) 2000 + 800 + 90 + 6 (d) 2000 + 900 + 80 +6

(c) The number in which the place value of 5 is 50 =

(a) 5098 (b) 1567

(c) 2453 (d) 3425

(d) A bakery had 82 cupcakes. They sold 47 cupcakes. How many cupcakes are left?

(a) 49 (b) 35

(c) 47 (d) 129

(e) The number 5002 can be written as:

(a) 5000 + 2000 (b) 5000 +2

(c) 500 + 2 (d) 50 + 2

Q2. Fill in the missing numbers.

1001			1004				1008		1010
1011					1016				1020
		1023						1029	
1031			1034				1038		
					1046				1050

Q3. Crack this.

1. Sanvi set her 4-digit ATM PIN using the following clues.

Can you find her PIN?

(a) The place value of 3 in the number is 3000.

(b) The digit at the hundreds place is the largest 1-digit even number.

(c) The digit at the ones place is the predecessor of the digit at the thousands place

(d) The number contains a 0 in one of the places.

Q4. Use the given numbers to complete the magic grid. The numbers in each row and column must add up to 15. Use each number from 1 to 9 only once.

		6
	5	
4		

Q5. Do worksheet given in book. (Page no. – 36, 52 and 67) **(This *work to be done in book)***

ART INTEGRATED ACTIVITY (1.4.4)

- Make a handmade abacus model. (Roll no. 1- 5)
- Make a robot model using different shapes. (Roll no. 6- 10)
- Make a tree model representing Even and Odd numbers. (Roll no. 11- 17)

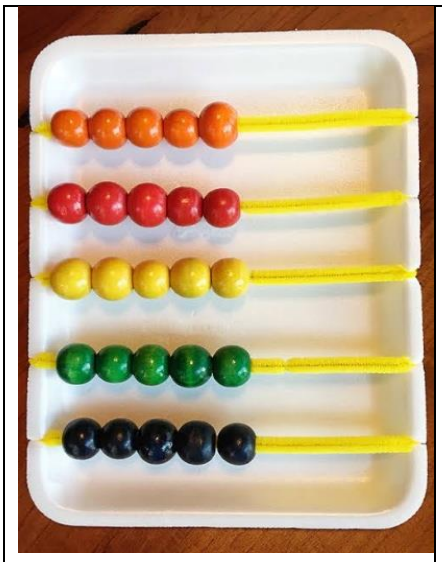

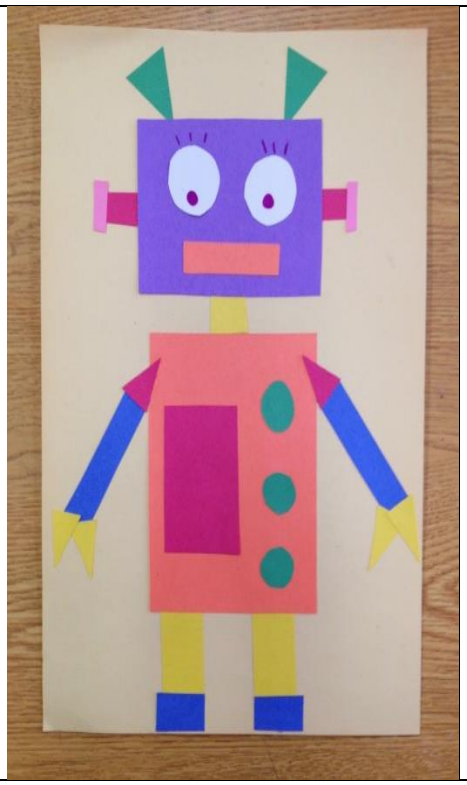

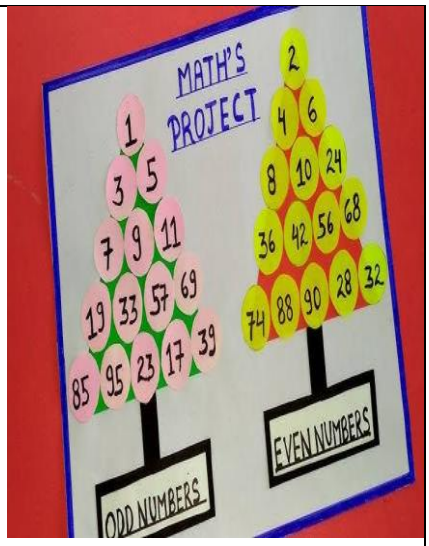

Here are some examples which can help you to make the models.

ENVIRONMENTAL STUDIES

- **Read chapter no. 4 and 5. Find out any 10 difficult words, learn spell difficult words and write it 2 times in your notebook .**
- **Write one-page cursive writing daily. (Refer to E.V.S textbook) (To be done in a separate notebook**

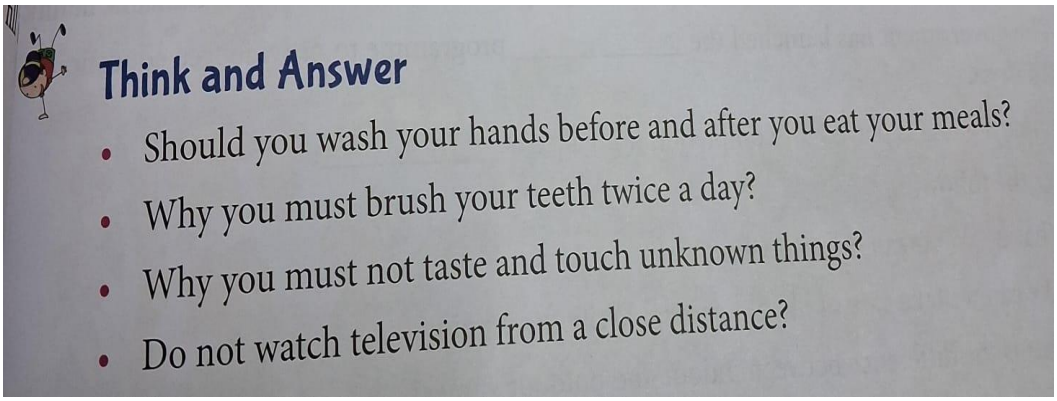

- **Answer these questions:**

Think and Answer

- Should you wash your hands before and after you eat your meals?
- Why you must brush your teeth twice a day?
- Why you must not taste and touch unknown things?
- Do not watch television from a close distance?

- **Paste pictures of any 5 internal body parts and 5 external body parts and name them. (To be done in scrapbook)**

- **Paste picture of any five indoor game and five outdoor game in your scrapbook.**

- **Observe the animated video and understand the concept.**
  Links are given below:

  (Note: Type the URL in the google search and watch the following videos.)

  1.Cocoon (Silkworm):

  https://youtu.be/XoOV_ym3uRw?si=doLETmN2YDRCOT2X

  2.Charkha

  :https://youtu.be/LgMsp-yNlBE?si=aT1lZv-xfK7H_rHp

  3.Uniforms of different occupation:

  https://youtu.be/2wsnUf7v8WQ?si=5RpP97WUAjydVplu

  4.Types of houses:

  https://youtu.be/csVoqwAHHgE?si=e13Lb-wsEugYHN1J

ART INTEGRATED PROJECT (ENVIRONMENTAL STUDIES)

- **Make a model of the following .**

  1.Heart or

  2.Brain

COMPUTER

1.**Make a model on any one hardware devices (Monitor, CPU, Mouse, Printer, Speaker etc)**

2.Read ch-3 (Fun with Paint)
find and underline the difficult words of ch-3

GENERAL KNOWLEDGE

1.Our country is divided into 28 states and 8 union territories. Learn the state, union territories and their capitals given on page no. 25,26 in GK book.

2.Some countries are the neighbours of India. Make a chart of the neighbouring countries of India.

3.

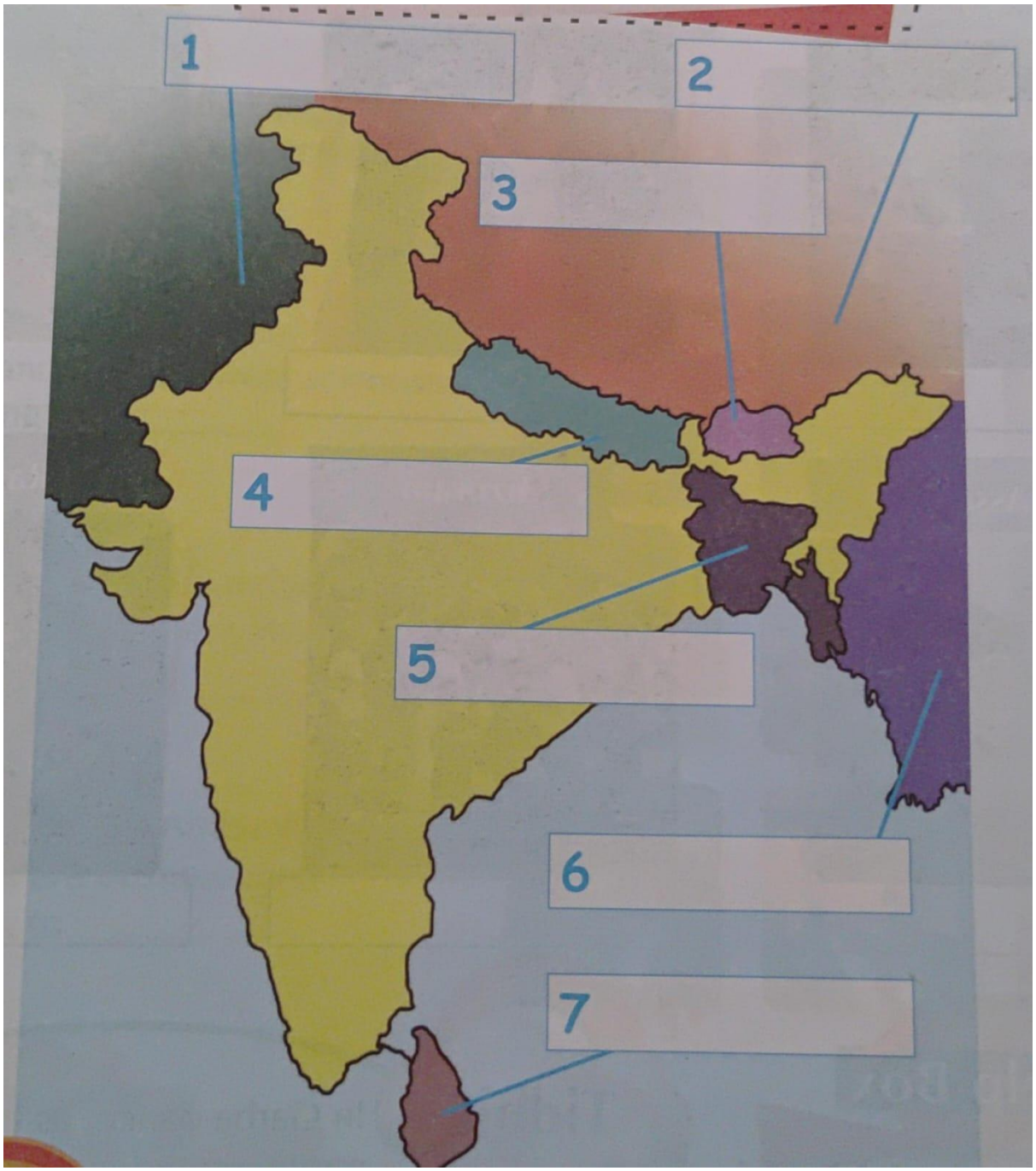

Make a chart on 5 famous monuments of our India and write at least 5 lines on it.

1
2
3
4
5
6
7